

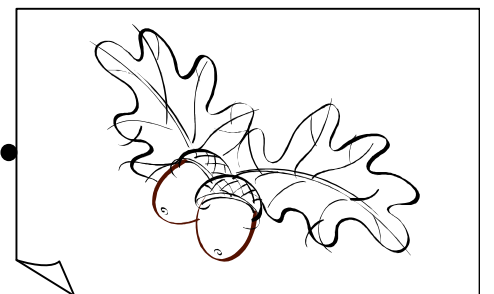


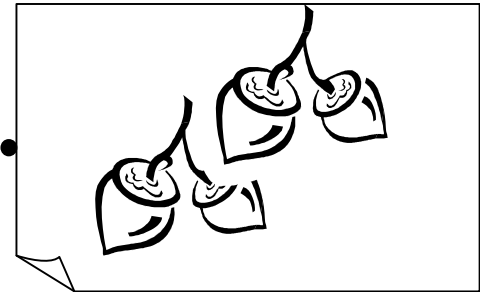







Relie chaque groupe d'animaux à la collection de glands qui lui correspond :



- 1
- 5
- 2
- 4
- 3